# X100/301

NATIONAL QUALIFICATIONS 2003

WEDNESDAY, 21 MAY
9.00 AM – 10.10 AM

# MATHEMATICS
## HIGHER
Units 1, 2 and 3
Paper 1
(Non-calculator)

**Read Carefully**

1 **Calculators may NOT be used in this paper.**

2 Full credit will be given only where the solution contains appropriate working.

3 Answers obtained by readings from scale drawings will not receive any credit.

LIB X100/301 6/3/26570

SCOTTISH QUALIFICATIONS AUTHORITY ©

**ALL questions should be attempted.**

*Marks*

**1.** Find the equation of the line which passes through the point $(-1, 3)$ and is perpendicular to the line with equation $4x + y - 1 = 0$. **3**

**2.** (*a*) Write $f(x) = x^2 + 6x + 11$ in the form $(x + a)^2 + b$. **2**

(*b*) Hence or otherwise sketch the graph of $y = f(x)$. **2**

**3.** Vectors $\boldsymbol{u}$ and $\boldsymbol{v}$ are defined by $\boldsymbol{u} = 3\boldsymbol{i} + 2\boldsymbol{j}$ and $\boldsymbol{v} = 2\boldsymbol{i} - 3\boldsymbol{j} + 4\boldsymbol{k}$.
Determine whether or not $\boldsymbol{u}$ and $\boldsymbol{v}$ are perpendicular to each other. **2**

**4.** A recurrence relation is defined by $u_{n+1} = pu_n + q$, where $-1 < p < 1$ and $u_0 = 12$.

(*a*) If $u_1 = 15$ and $u_2 = 16$, find the values of $p$ and $q$. **2**

(*b*) Find the limit of this recurrence relation as $n \to \infty$. **2**

**5.** Given that $f(x) = \sqrt{x} + \dfrac{2}{x^2}$, find $f'(4)$. **5**

**6.**

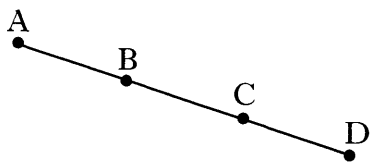

A and B are the points $(-1, -3, 2)$ and $(2, -1, 1)$ respectively.
B and C are the points of trisection of AD, that is AB = BC = CD.
Find the coordinates of D. **3**

**7.** Show that the line with equation $y = 2x + 1$ does not intersect the parabola with equation $y = x^2 + 3x + 4$. **5**

**8.** Find $\displaystyle\int_0^1 \frac{dx}{(3x+1)^{\frac{1}{2}}}$. **4**

**9.** Functions $f(x) = \dfrac{1}{x-4}$ and $g(x) = 2x + 3$ are defined on suitable domains.

(*a*) Find an expression for $h(x)$ where $h(x) = f(g(x))$. **2**

(*b*) Write down any restriction on the domain of $h$. **1**

**[Turn over for Questions 10 to 12 on *Page four***

*Marks*

**10.**

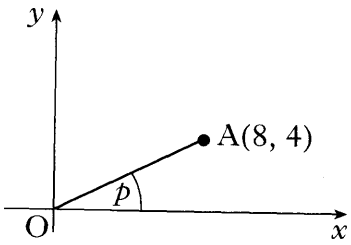

A is the point (8, 4). The line OA is inclined at an angle $p$ radians to the $x$-axis.

(*a*) Find the exact values of:

(i) $\sin(2p)$;

(ii) $\cos(2p)$. **5**

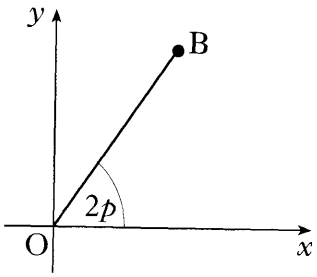

The line OB is inclined at an angle $2p$ radians to the $x$-axis.

(*b*) Write down the exact value of the gradient of OB. **1**

**11.**

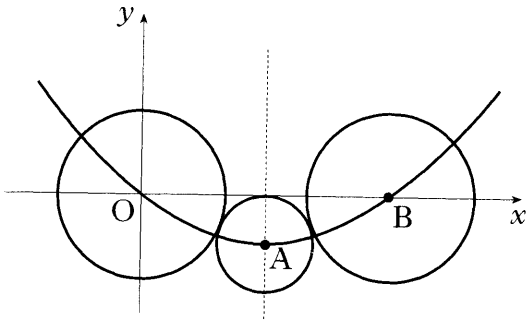

- O, A and B are the centres of the three circles shown in the diagram below.
- The two outer circles are congruent and each touches the smallest circle.
- Circle centre A has equation $(x - 12)^2 + (y + 5)^2 = 25$.
- The three centres lie on a parabola whose axis of symmetry is shown by the broken line through A.

(*a*) (i) State the coordinates of A and find the length of the line OA. **2**

(ii) Hence find the equation of the circle with centre B. **3**

(*b*) The equation of the parabola can be written in the form $y = px(x + q)$. Find the values of $p$ and $q$. **2**

**12.** Simplify $3\log_e(2e) - 2\log_e(3e)$ expressing your answer in the form $A + \log_e B - \log_e C$ where A, B and C are whole numbers. **4**

[*END OF QUESTION PAPER*]

# X100/303

NATIONAL QUALIFICATIONS 2003

WEDNESDAY, 21 MAY
10.30 AM – 12.00 NOON

# MATHEMATICS
## HIGHER
Units 1, 2 and 3
Paper 2

**Read Carefully**

1 **Calculators may be used in this paper.**

2 Full credit will be given only where the solution contains appropriate working.

3 Answers obtained by readings from scale drawings will not receive any credit.

LIB X100/303 6/3/26570

SCOTTISH QUALIFICATIONS AUTHORITY ©

**ALL questions should be attempted.**

*Marks*

**1.** $f(x) = 6x^3 - 5x^2 - 17x + 6$.

(*a*) Show that $(x - 2)$ is a factor of $f(x)$.

(*b*) Express $f(x)$ in its fully factorised form. **4**

**2.**

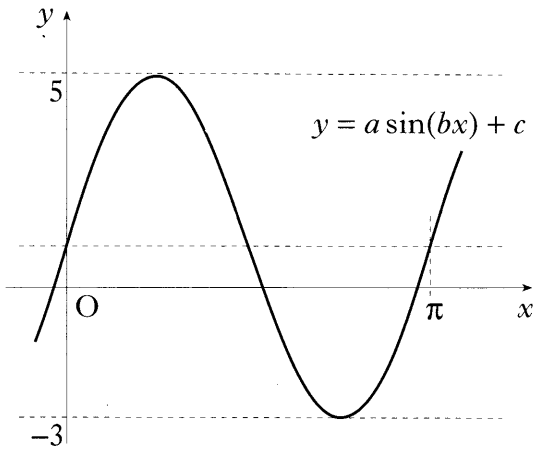

The diagram shows a sketch of part of the graph of a trigonometric function whose equation is of the form $y = a\sin(bx) + c$.

Determine the values of $a$, $b$ and $c$. **3**

**3.**

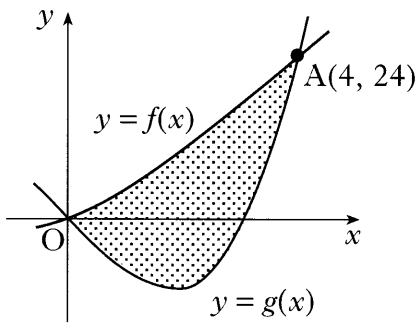

The incomplete graphs of $f(x) = x^2 + 2x$ and $g(x) = x^3 - x^2 - 6x$ are shown in the diagram. The graphs intersect at A(4, 24) and the origin.

Find the shaded area enclosed between the curves. **5**

**4.** (*a*) Find the equation of the tangent to the curve with equation $y = x^3 + 2x^2 - 3x + 2$ at the point where $x = 1$. **5**

(*b*) Show that this line is also a tangent to the circle with equation $x^2 + y^2 - 12x - 10y + 44 = 0$ and state the coordinates of the point of contact. **6**

**[Turn over**

*Marks*

**5.**

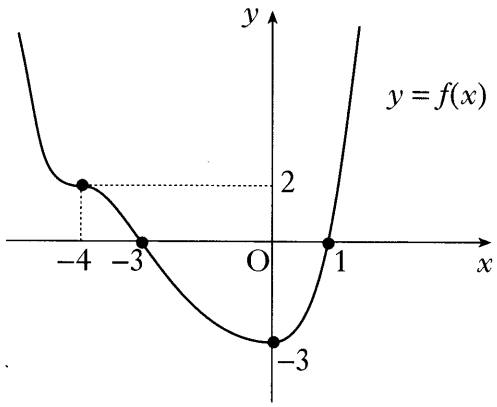

The diagram shows the graph of a function $f$.

$f$ has a minimum turning point at $(0, -3)$ and a point of inflexion at $(-4, 2)$.

(*a*) Sketch the graph of $y = f(-x)$. **2**

(*b*) On the same diagram, sketch the graph of $y = 2f(-x)$. **2**

**6.** If $f(x) = \cos(2x) - 3\sin(4x)$, find the exact value of $f'\left(\frac{\pi}{6}\right)$. **4**

**7.**

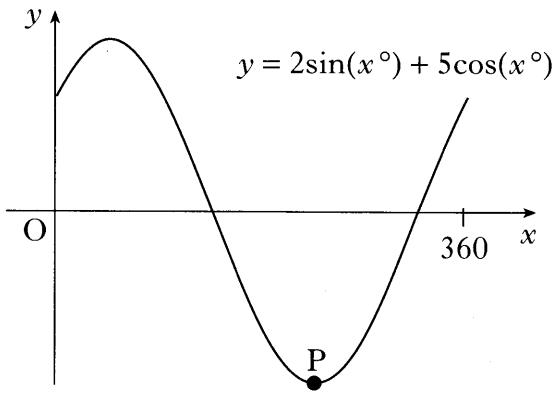

Part of the graph of $y = 2\sin(x°) + 5\cos(x°)$ is shown in the diagram.

(*a*) Express $y = 2\sin(x°) + 5\cos(x°)$ in the form $k\sin(x° + a°)$ where $k > 0$ and $0 \leq a < 360$. **4**

(*b*) Find the coordinates of the minimum turning point P. **3**

**8.**

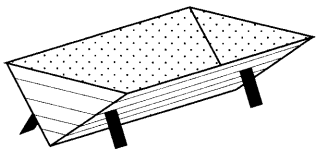

An open water tank, in the shape of a triangular prism, has a capacity of 108 litres. The tank is to be lined on the inside in order to make it watertight.

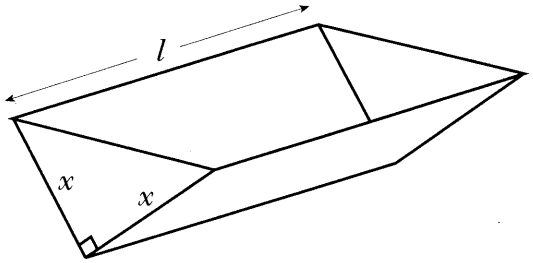

The triangular cross-section of the tank is right-angled and isosceles, with equal sides of length $x$ cm. The tank has a length of $l$ cm.

(*a*) Show that the surface area to be lined, $A$ cm$^2$, is given by $A(x) = x^2 + \frac{432000}{x}$. **3**

(*b*) Find the value of $x$ which minimises this surface area. **5**

*Marks*

**9.**

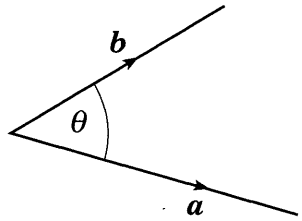

The diagram shows vectors $\boldsymbol{a}$ and $\boldsymbol{b}$.
If $|\boldsymbol{a}| = 5$, $|\boldsymbol{b}| = 4$ and $\boldsymbol{a}.(\boldsymbol{a} + \boldsymbol{b}) = 36$, find the size of the acute angle $\theta$ between $\boldsymbol{a}$ and $\boldsymbol{b}$. **4**

**10.** Solve the equation $3\cos(2x) + 10\cos(x) - 1 = 0$ for $0 \leq x \leq \pi$, correct to 2 decimal places. **5**

**11.** (*a*) (i) Sketch the graph of $y = a^x + 1$, $a > 2$.
(ii) On the same diagram, sketch the graph of $y = a^{x+1}$, $a > 2$. **2**

(*b*) Prove that the graphs intersect at a point where the $x$-coordinate is $\log_a\left(\frac{1}{a-1}\right)$. **3**

[*END OF QUESTION PAPER*]